Day 1

Kickstart Corner October

Name: _____ Date: ___/___/___

#1

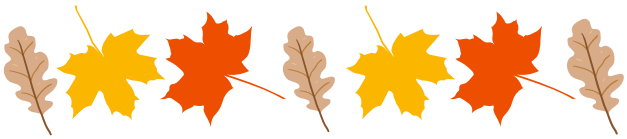

Circle the type of pattern.

Growing Pattern

Repeating Pattern

#2

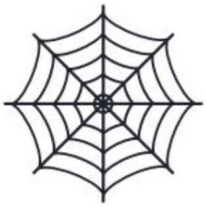

Color in the fraction four eighths.

#3

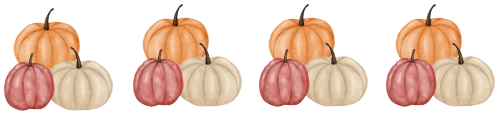

Write an equation to match the picture.

#4 Write an even number greater than 29.

#5

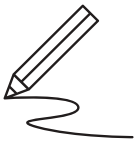

Draw a four sided quadrilateral.

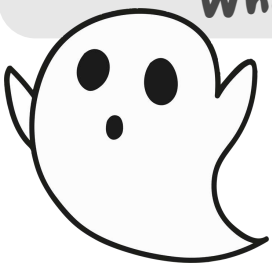

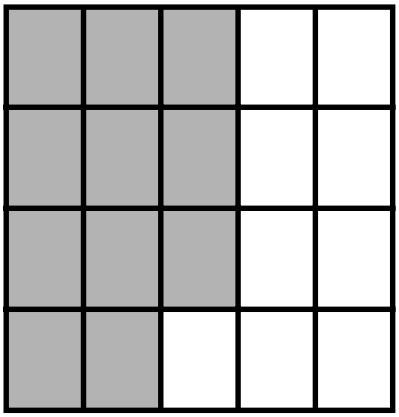

What is the area the ghost haunted?

A = ___sq ft

Copyright © 2024 K12mathworksheets.com

Day 2

Kickstart Corner October

Name: _____ Date: ___/___/___

#1 Fill in the missing numbers.

[ ] 56 [ ] [ ] 123 [ ]

#2

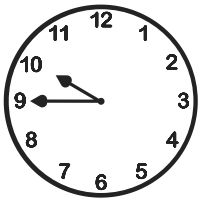

What time is it?

__:__

#3 Multiply by 1

1 x 5 =

15 x 1 =

9 x 1 =

#4 Finish the fact family.

8 + 2 = 10

10 - 2 = 8

#5 Show 47 cents with the fewest coins possible.

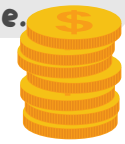

Break the candy into four equal groups.

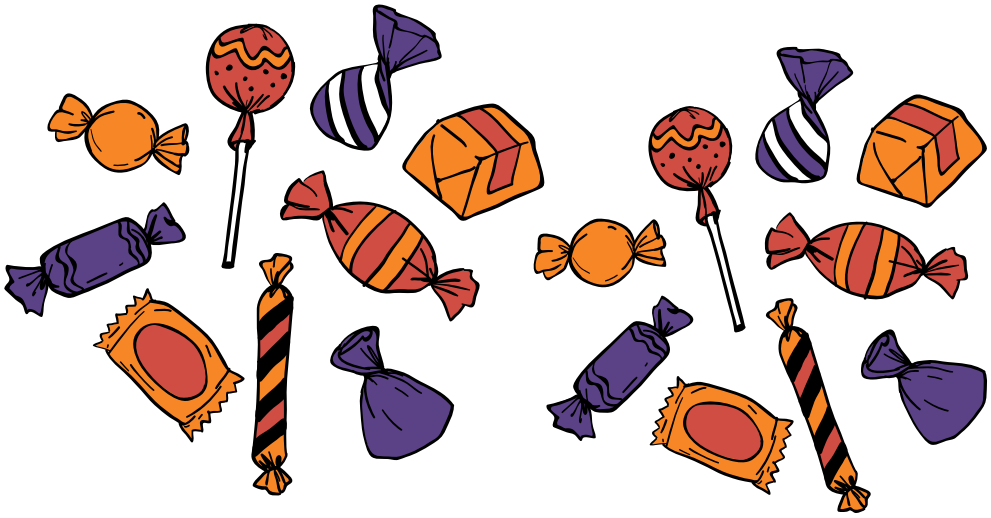

Copyright © 2024 K12mathworksheets.com

Day 3

Kickstart Corner October

Name: _____ Date: ___/___/___

#1

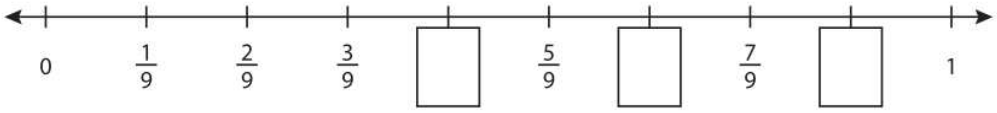

Write the missing fractions.

#2

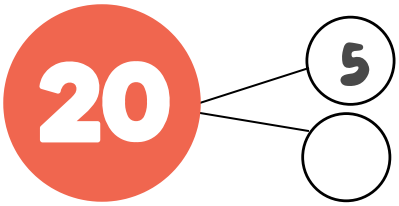

Fill in the missing factor.

#3 Write standard form.

Three hundred and six

#4

#5 Multiply by 0

0 x 9 =

13 x 0 =

Circle two ways that show 147

100 + 20 + 20 + 7

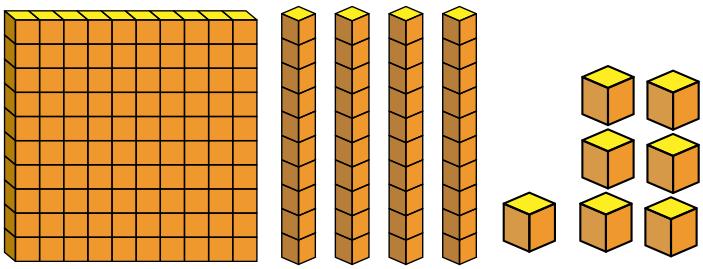

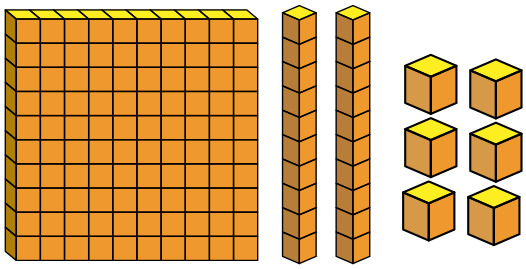

100 + 40 + 6

Copyright © 2024 K12mathworksheets.com

Day 4

Kickstart 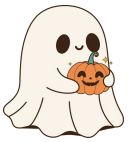 Corner October

Name: _____ Date: ___/___/___

#1

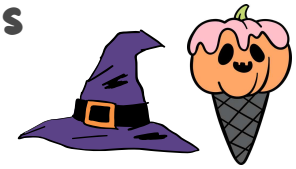

Write the name of these 3D shapes

_____

_____

#2

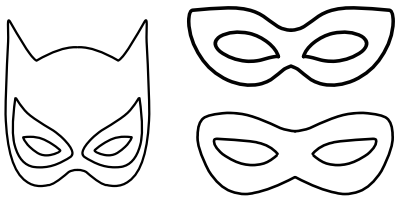

Color 2/3 of the masks.

#3 Finish the fact family.

5 + 4 = 9

9 - 4 = 5

#4

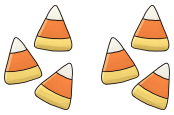

Write an equation to match the picture.

X =

#5 How many hours is 120 minutes?

Which set of lines are PARALLEL?

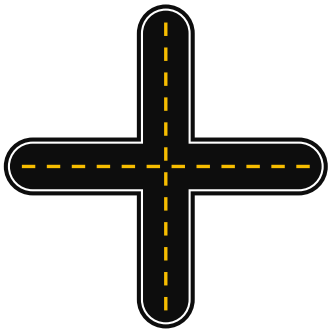

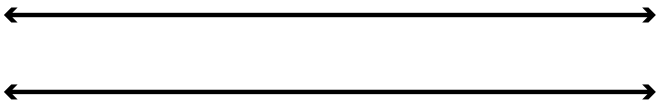

Copyright © 2024 K12mathworksheets.com

Day 5

Kickstart 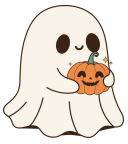 Corner October

Name: _____ Date: ___/___/___

#1

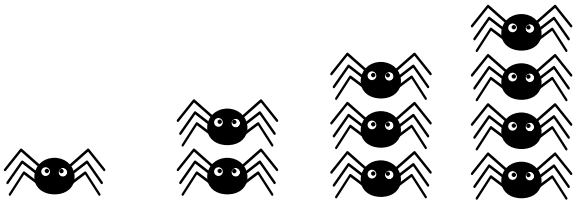

Circle the type of pattern.

Growing Pattern

Repeating Pattern

#2

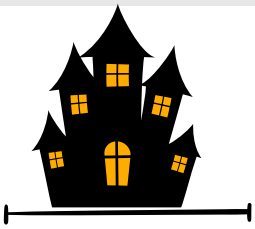

Circle the correct unit of measure.

inches

feet

miles

#3 Write the expanded form.

286

____ + ____ + ___

#4

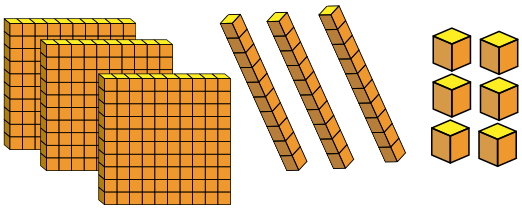

What value is shown?

#5

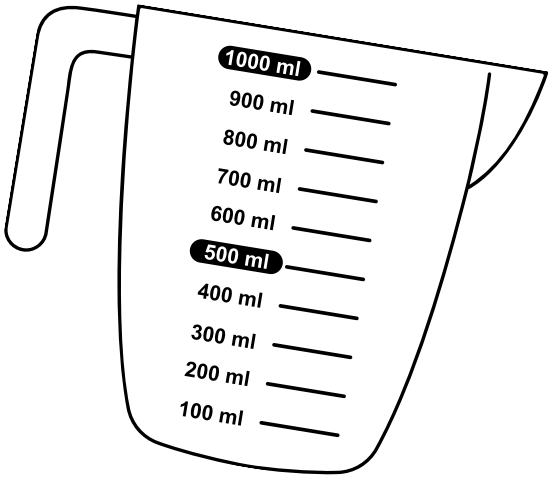

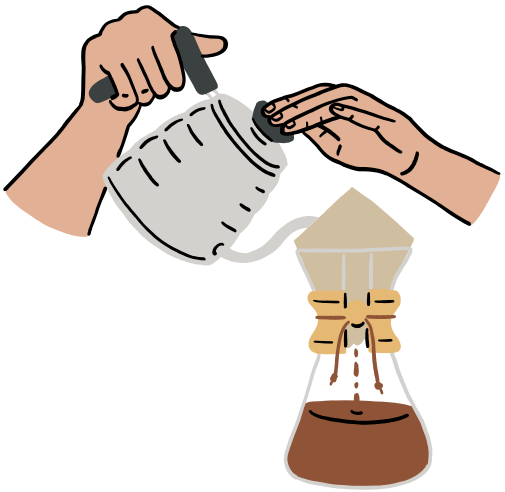

Draw a volume of 800 ml for the magical brew.

Copyright © 2024 K12mathworksheets.com