Name: _____

Identify the Lines

Identify the pair of lines as parallel, perpendicular, or intersecting.
Write your answer in the box.

1)

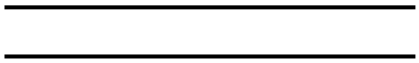

2)

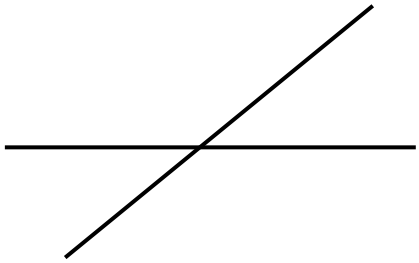

3)

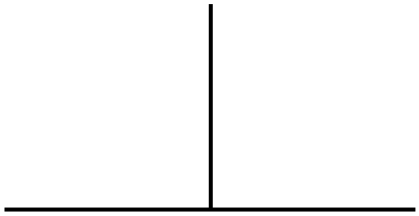

4)

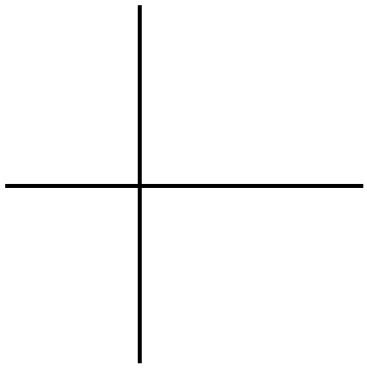

5)

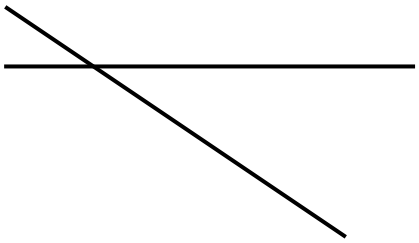

6)

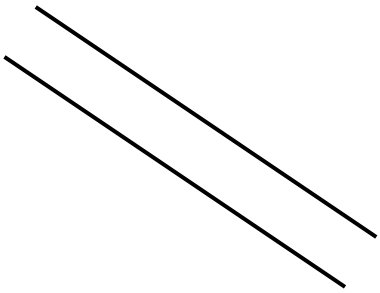

© copyright 2023 For Personal and Educational Use Only https://k12mathworksheets.com

Name: _____

Identify the Lines

Identify the pair of lines as parallel, perpendicular, or intersecting.
Write your answer in the box.

1)

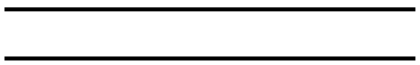

Parallel

2)

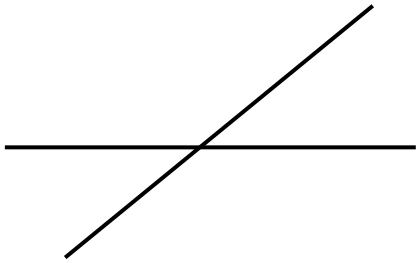

Intersecting

3)

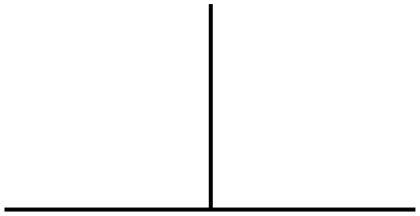

Perpendicular

4)

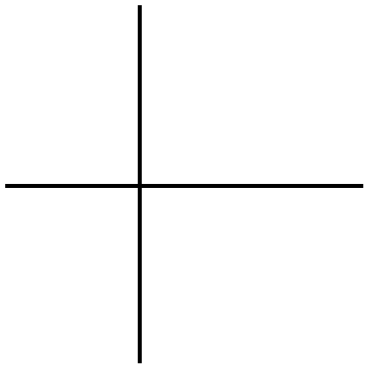

Perpendicular

5)

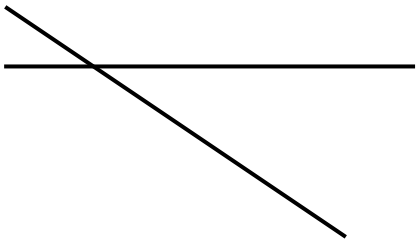

Intersecting

6)

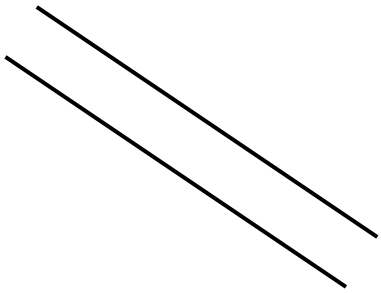

Parallel

© copyright 2023 For Personal and Educational Use Only https://k12mathworksheets.com