Name: _____

Volume of Spheres

Find the volume.

1)

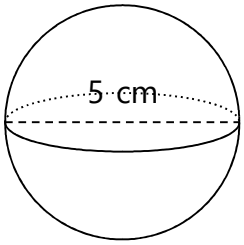

_____

2)

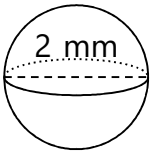

_____

3)

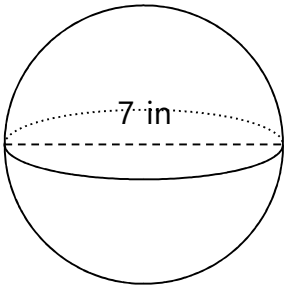

_____

4)

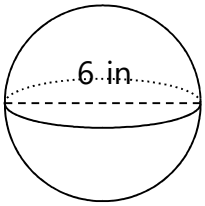

_____

5)

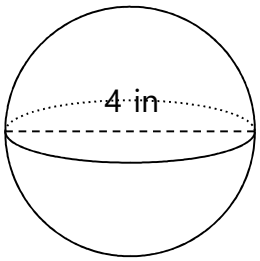

_____

6)

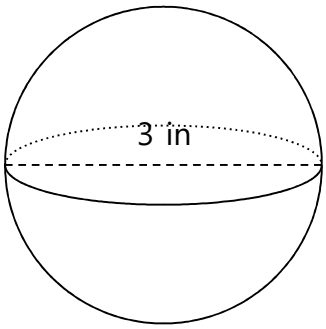

_____

© copyright 2023 For Personal and Educational Use Only https://k12mathworksheets.com

Name: _____

Volume of Spheres

Find the volume.

1)

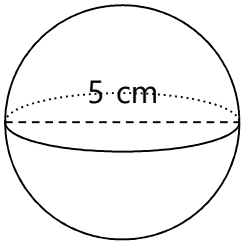

V = 65 cm^3

2)

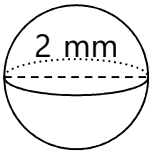

V = 4 mm^3

3)

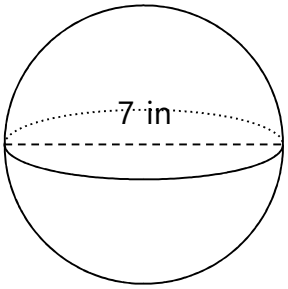

V = 180 in^3

4)

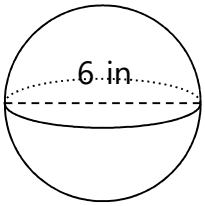

V = 113 in^3

5)

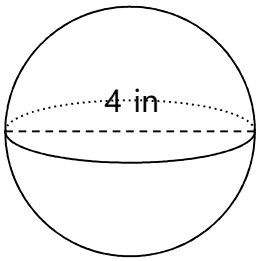

V = 34 in^3

6)

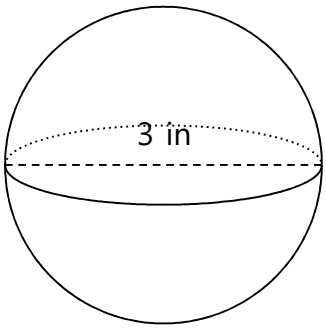

V = 14 in^3

© copyright 2023 For Personal and Educational Use Only https://k12mathworksheets.com