Name: _____

Partitioning Rectangles

Partition the rectangle into two equal shares.

Partition the rectangle into three equal shares.

Partition the rectangle into four equal shares.

Partition the rectangle into five equal shares.

Partition the rectangle into six equal shares.

Partition the rectangle into eight equal shares.

© copyright 2023 For Personal and Educational Use Only https://k12mathworksheets.com

Name: _____

Partitioning Rectangles

Partition the rectangle into two equal shares.

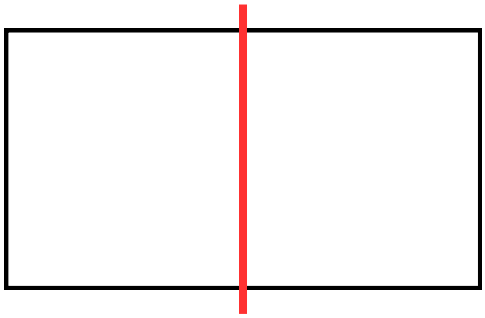

Partition the rectangle into three equal shares.

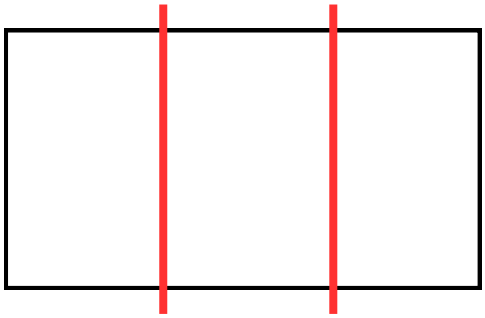

Partition the rectangle into four equal shares.

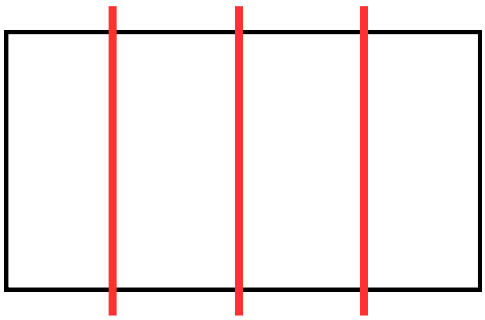

Partition the rectangle into five equal shares.

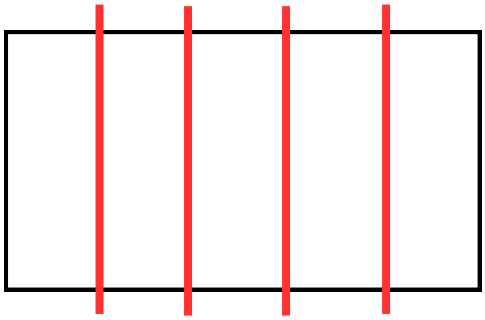

Partition the rectangle into six equal shares.

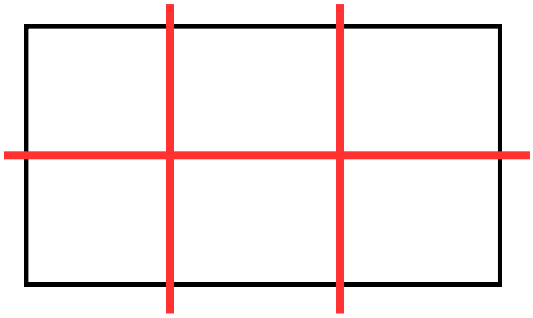

Partition the rectangle into eight equal shares.

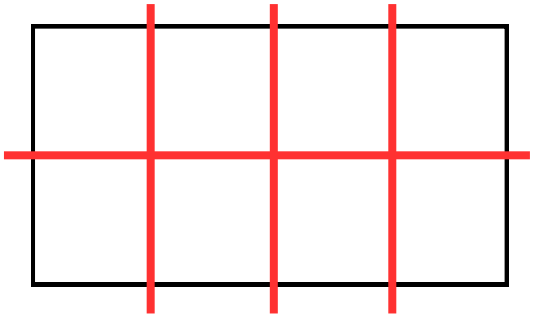

© copyright 2023 For Personal and Educational Use Only https://k12mathworksheets.com

Name: _____

Partitioning Rectangles

Partition the rectangle into two equal shares.

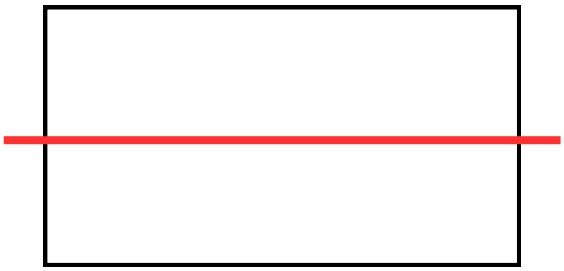

Partition the rectangle into three equal shares.

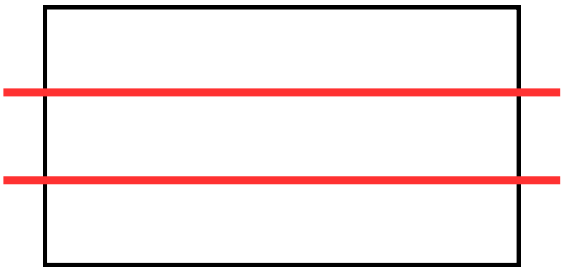

Partition the rectangle into four equal shares.

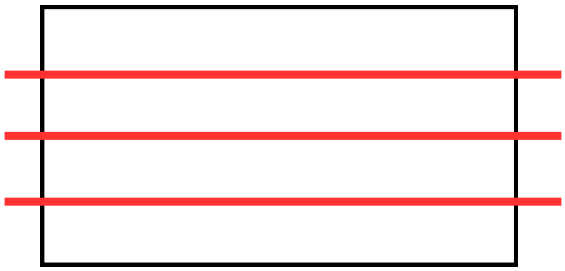

Partition the rectangle into five equal shares.

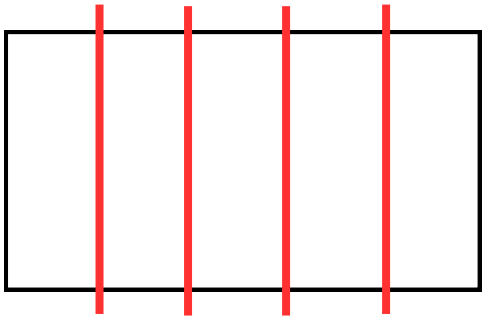

Partition the rectangle into six equal shares.

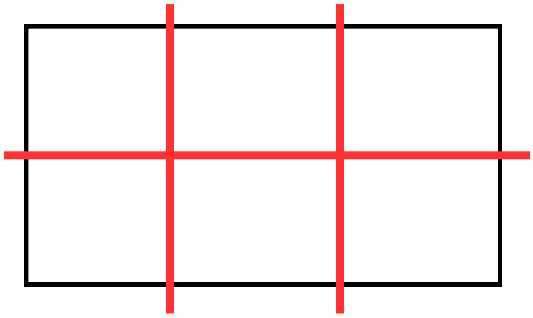

Partition the rectangle into eight equal shares.

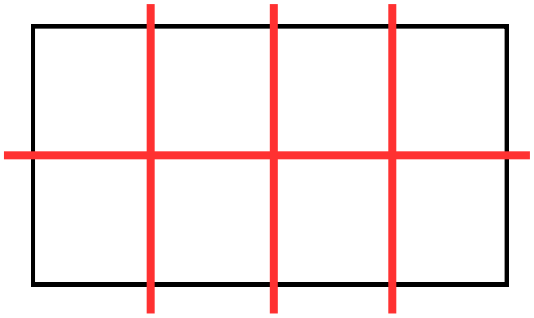

© copyright 2023 For Personal and Educational Use Only https://k12mathworksheets.com