Name: _____

Area of Composite Shapes

Find the area.

1)

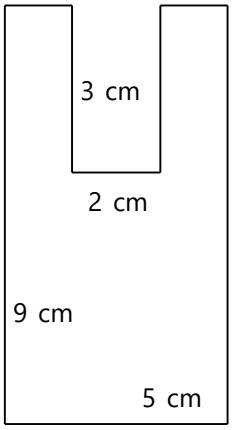

2)

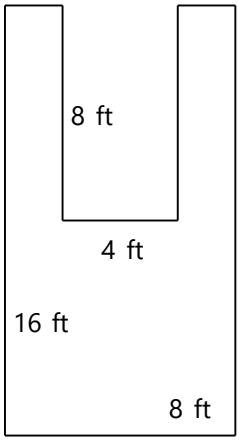

3)

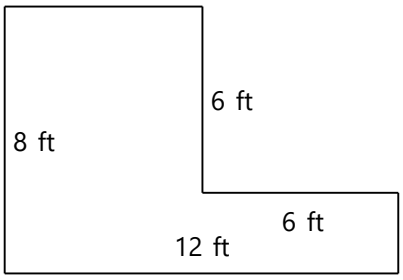

4)

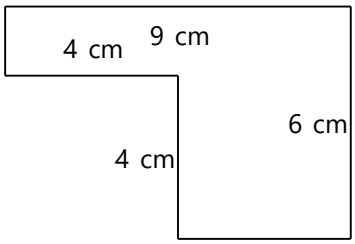

5)

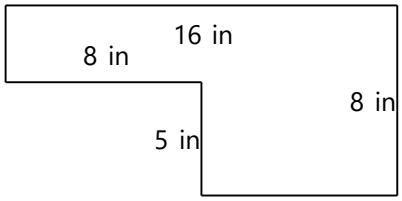

6)

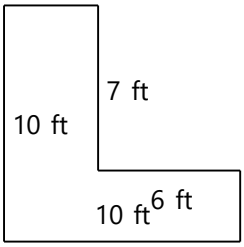

© copyright 2023 For Personal and Educational Use Only https://k12mathworksheets.com

Name: _____

Area of Composite Shapes

Find the area.

1)

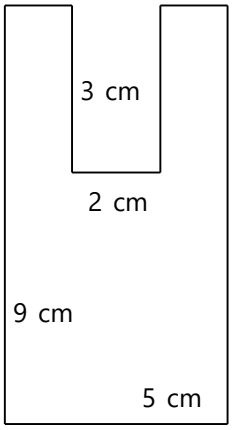

A = 39 cm^2

2)

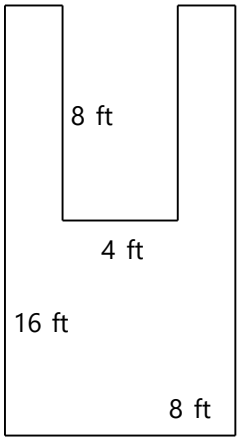

A = 96 ft^2

3)

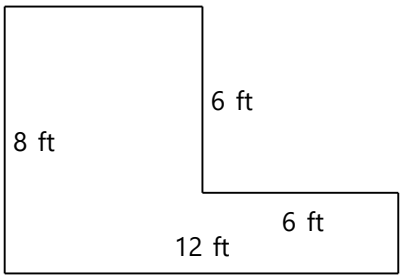

A = 60 ft^2

4)

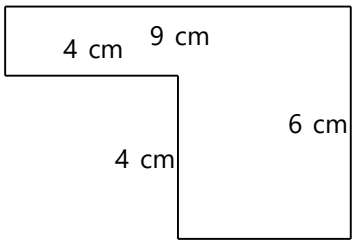

A = 38 cm^2

5)

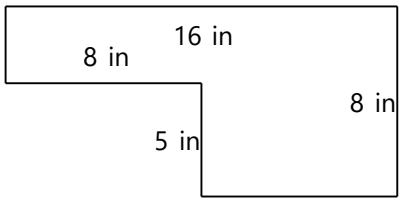

A = 88 in^2

6)

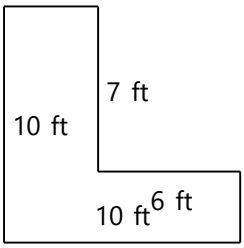

A = 58 ft^2

© copyright 2023 For Personal and Educational Use Only https://k12mathworksheets.com