More or Less?

Circle the object with MORE.

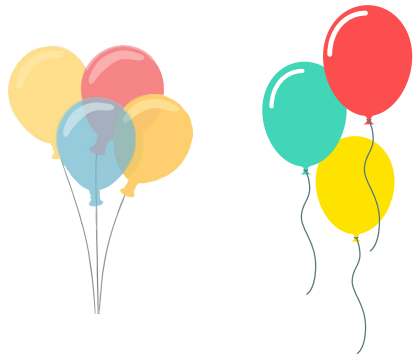

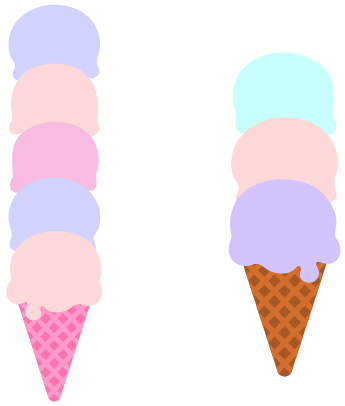

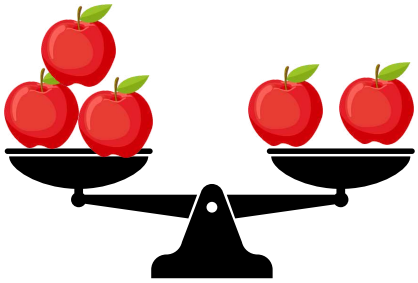

Circle the object with LESS.

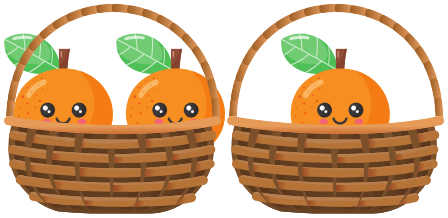

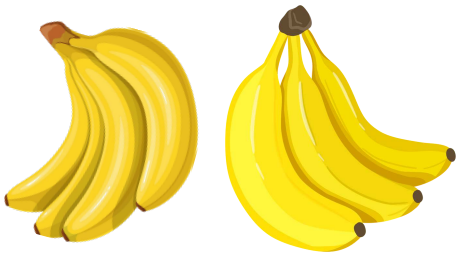

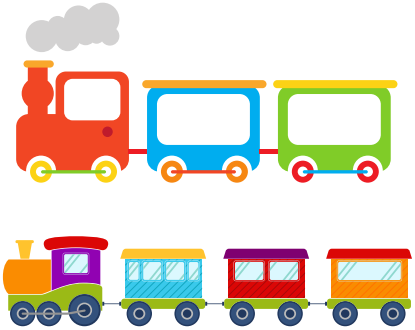

Circle the object with EQUAL amounts.

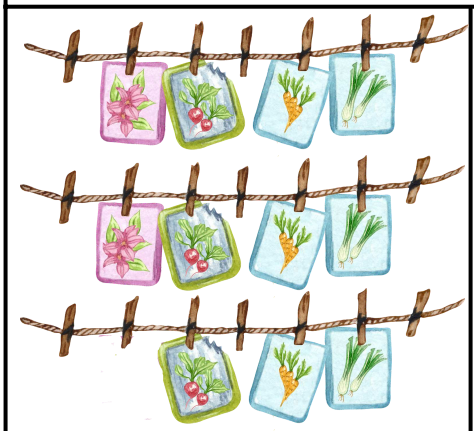

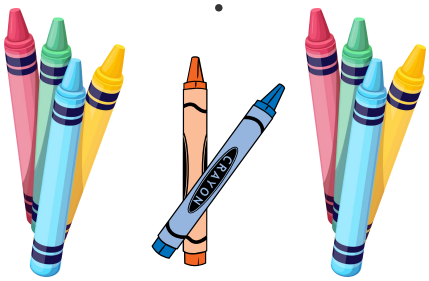

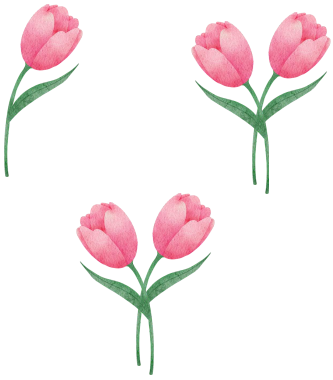

© k12mathworksheets.com. For Personal and Education Use Only.

More or Less?

Circle the object with MORE.

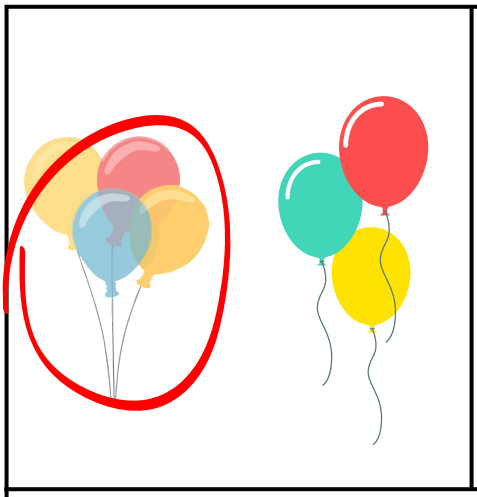

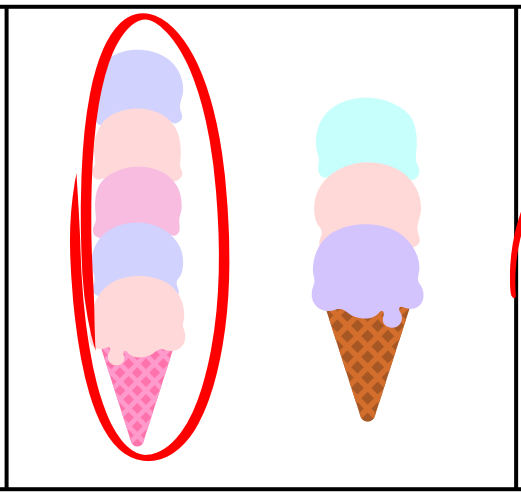

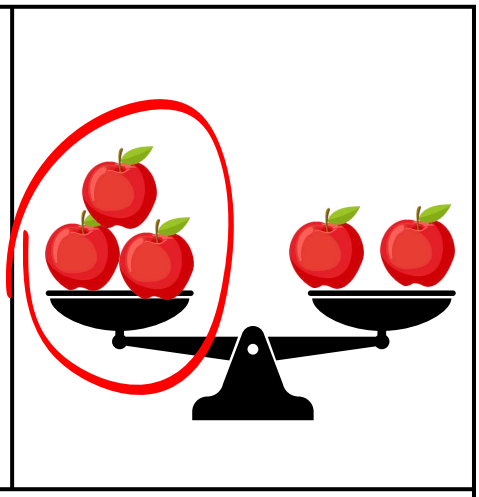

Circle the object with LESS.

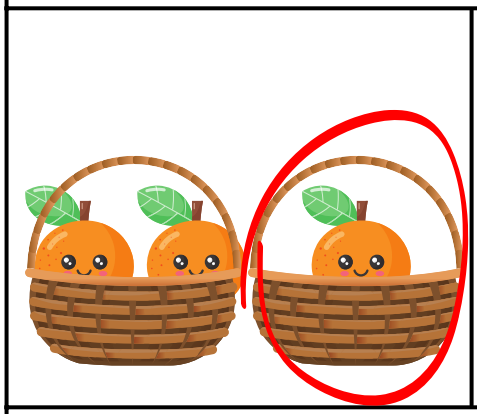

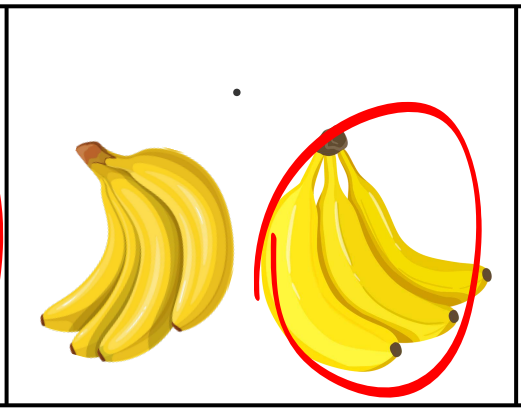

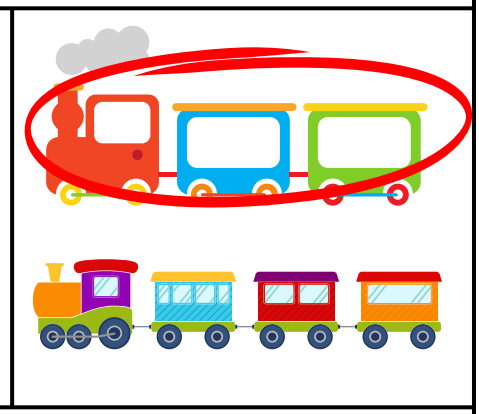

Circle the object with EQUAL amounts.

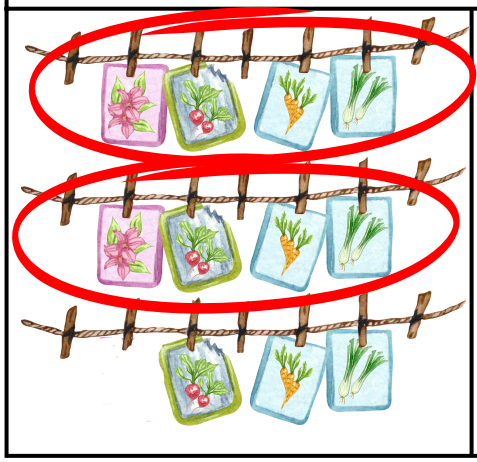

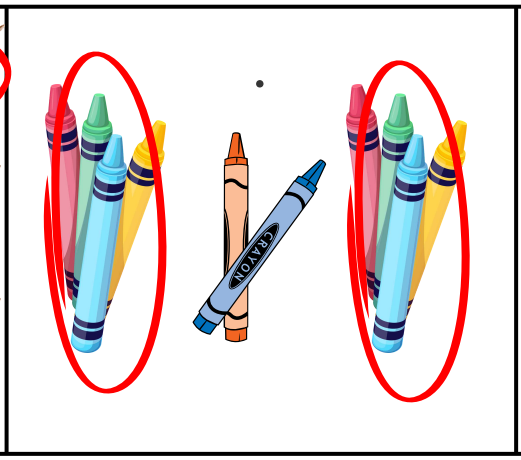

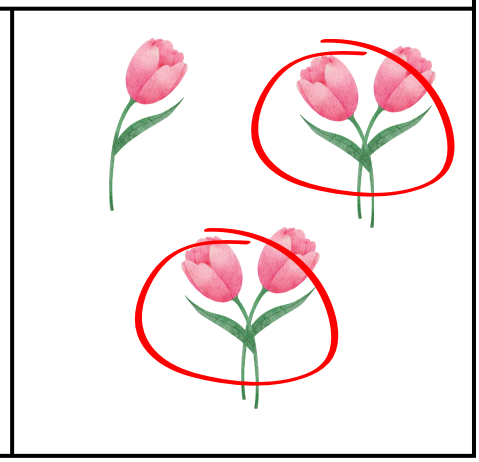

© k12mathworksheets.com. For Personal and Education Use Only.